February
Made for Mornings

Math

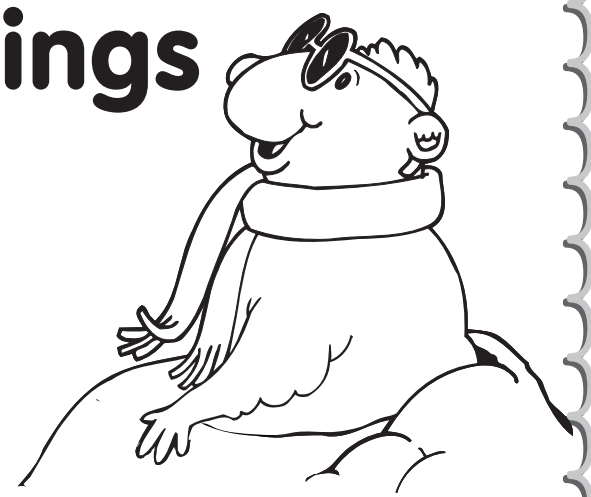

Name _____

©The Mailbox®

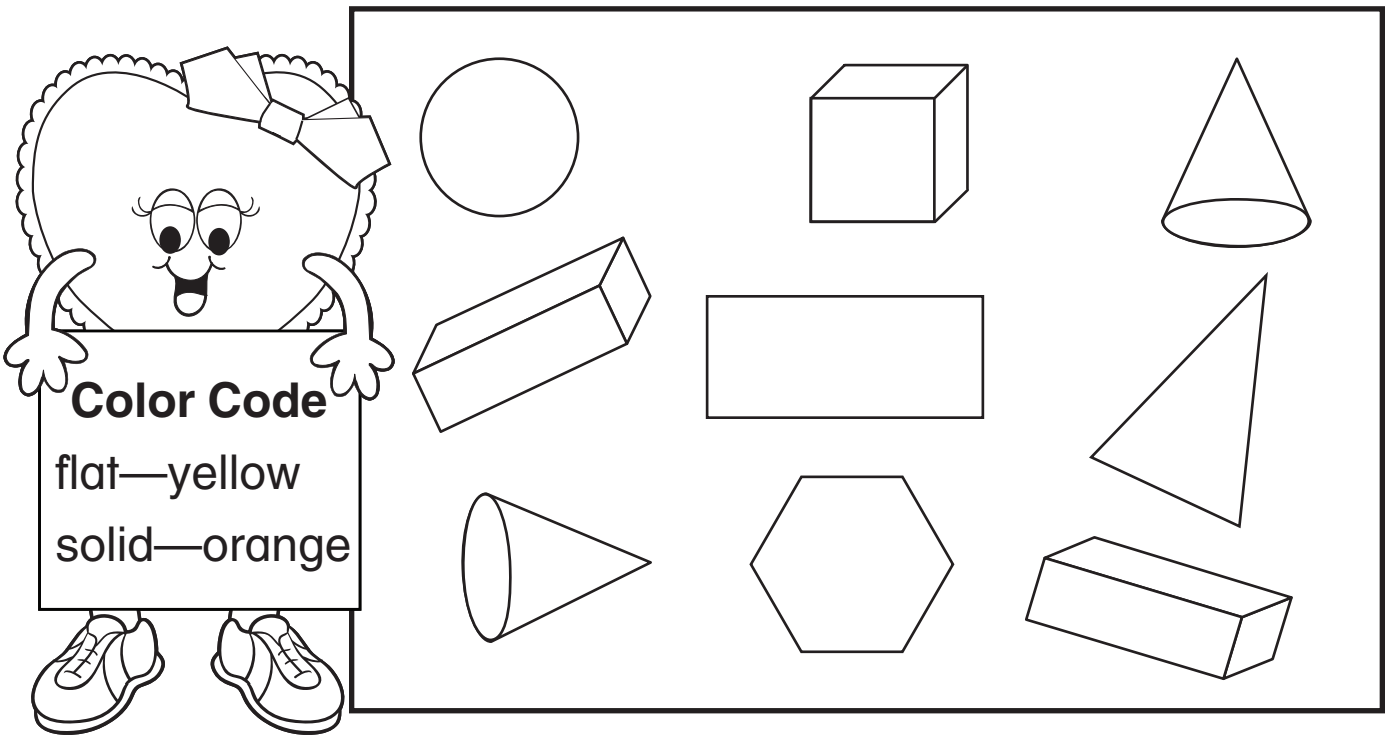

Flat and solid shapes

Color by the code.

©The Mailbox®

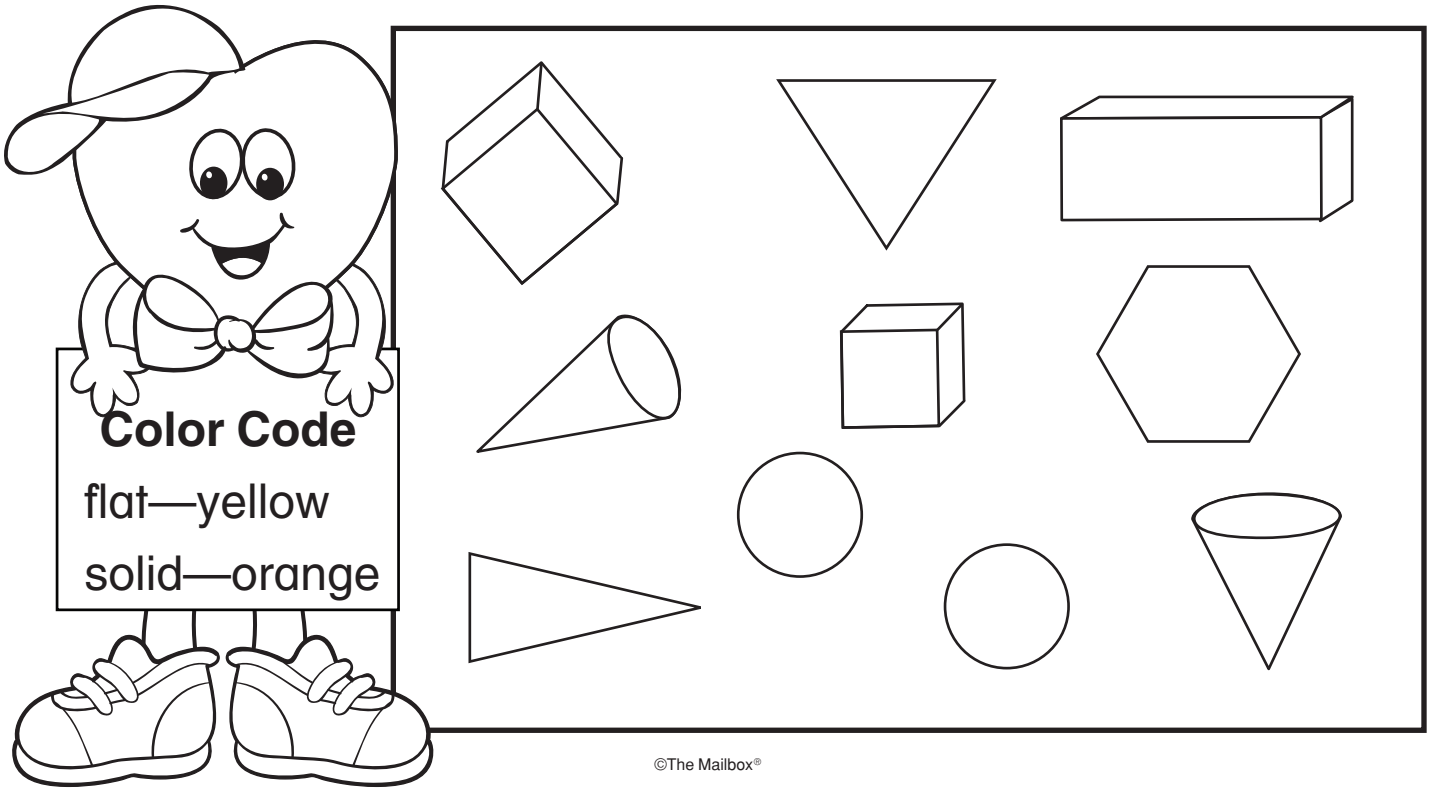

Color by the code.

©The Mailbox®

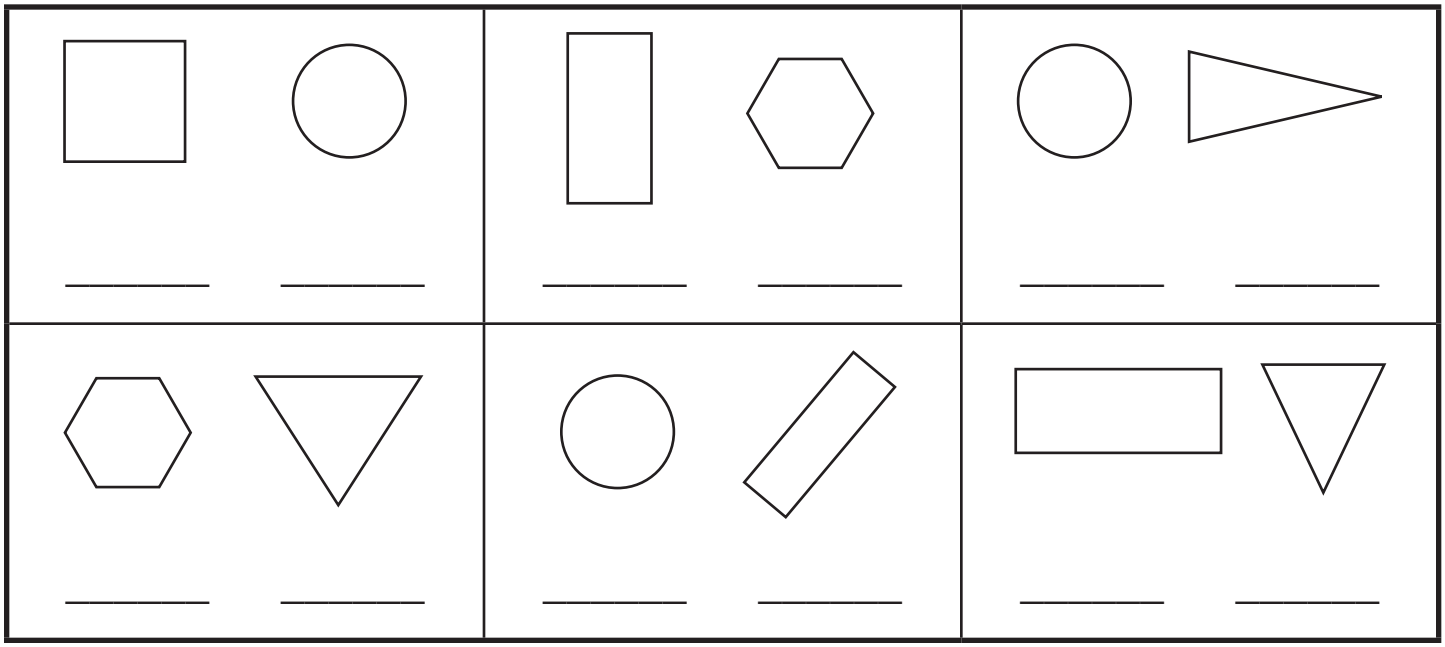

Write how many sides.

Color the shape with more sides.

©The Mailbox®

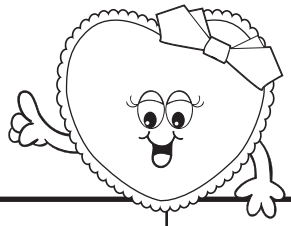

Look at each set of tally marks.

Circle the matching number.

2 3 4	3 4 5	4 5 6	7 8 9
8 9 10	8 9 10	4 5 6	7 8 9

©The Mailbox®

Read each number.

Draw tally marks to match.

4	6
3	9
5	8
7	10

©The Mailbox®